Finding More and Less

Name:

Compare the number of shapes.

1)

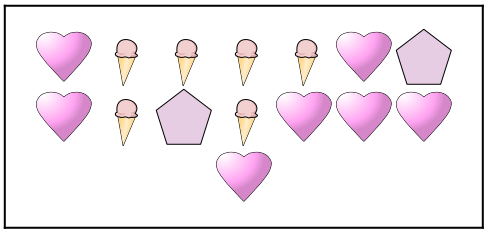

Are there less 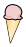 or less 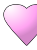 ?

A. 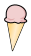

B. 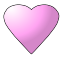

2)

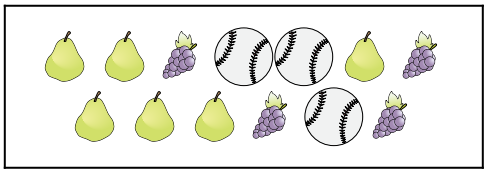

Are there less 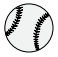 or less 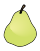 ?

A. 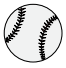

B. 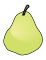

3)

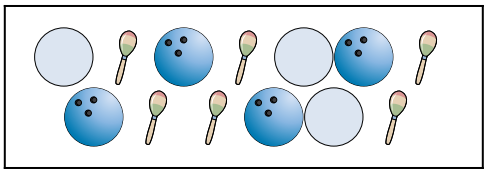

Are there less 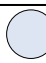 or less 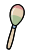 ?

A. 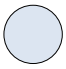

B. 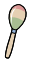

4)

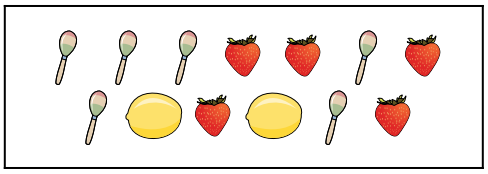

Are there less 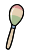 or less 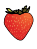 ?

A. 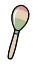

B. 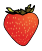

5)

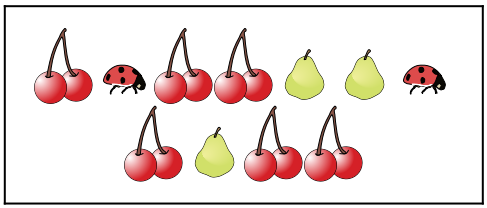

Are there less 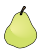 or less 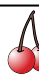 ?

A. 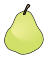

B. 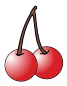

6)

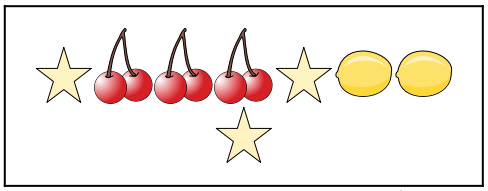

Are there more 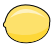 or more 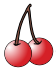 ?

A. 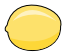

B. 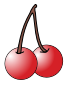

Answers

1. _____
2. _____
3. _____
4. _____
5. _____
6. _____

Finding More and Less

Name: **Answer Key**

Compare the number of shapes.

1)

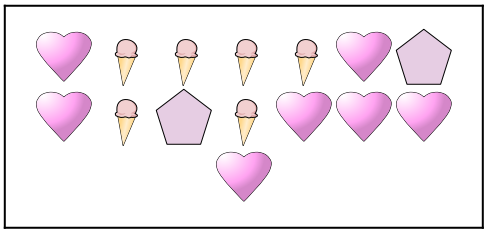

Are there less 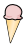 or less 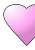 ?

A. 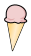

B. 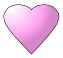

2)

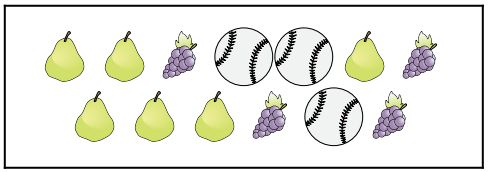

Are there less 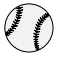 or less 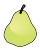 ?

A. 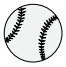

B. 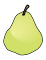

3)

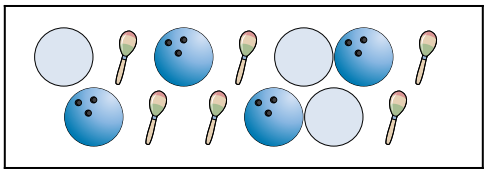

Are there less 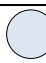 or less 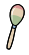 ?

A. 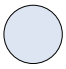

B. 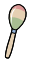

4)

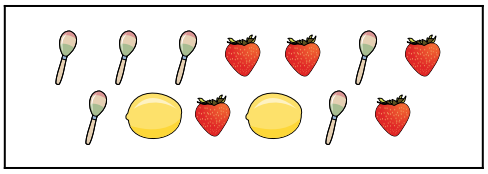

Are there less 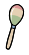 or less 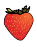 ?

A. 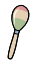

B. 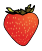

5)

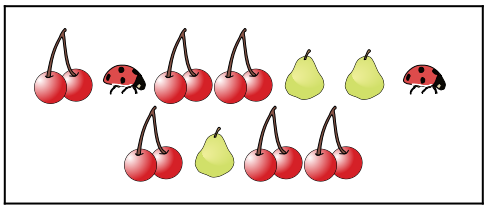

Are there less 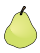 or less 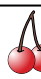 ?

A. 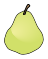

B. 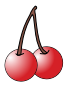

6)

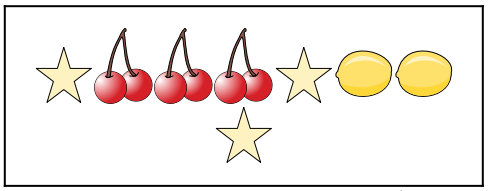

Are there more 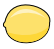 or more 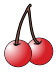 ?

A. 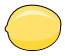

B. 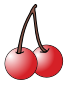

Answers

1. A
2. A
3. A
4. B
5. A
6. B